B. Sc 2nd Semester (Honors) Practical Examination, 2020-2021

ZOOLOGY

Course Title: Non-Chordates II

Course Code: UG/ZOOH/201/C-3 **Course ID:** 22621

Time: 2 PM – 4 PM (2 Hours) **Full Marks:** 15

Q 1.

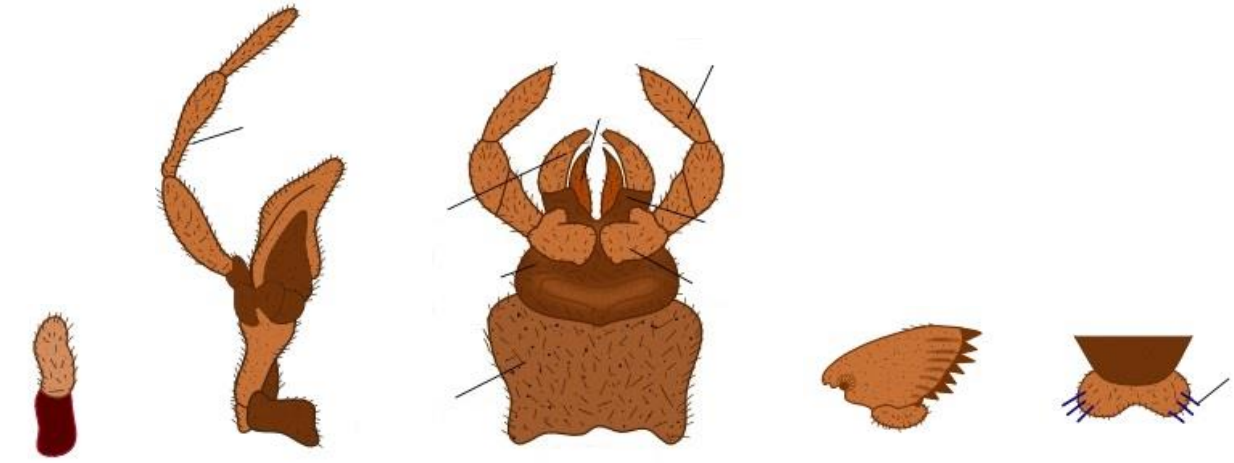

Identify the components of mouth parts of *Periplanata sp.* and describe it. **(1 + 2) = 3**

A) B) C) D) E)

Q 2.

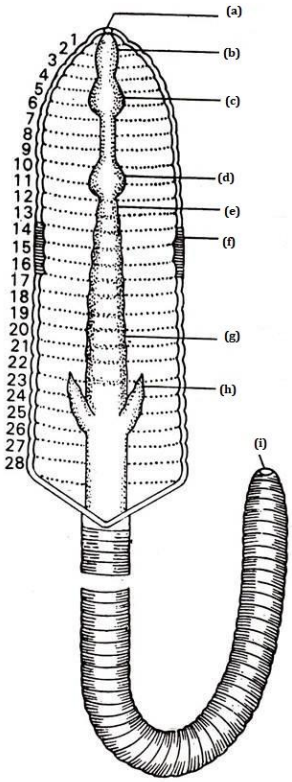

Label the following diagram and briefly describe its parts. **(1½ + 1½) = 3**

Q 3. Write the identifying characters of the following specimens: **(4 x 1½) = 6**

A)

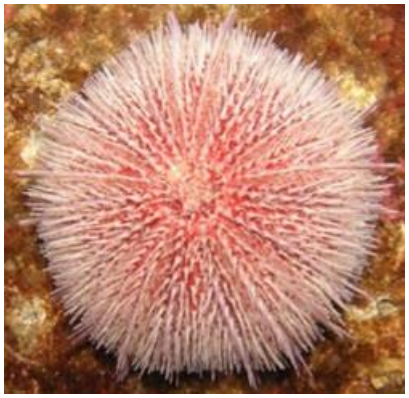

B)

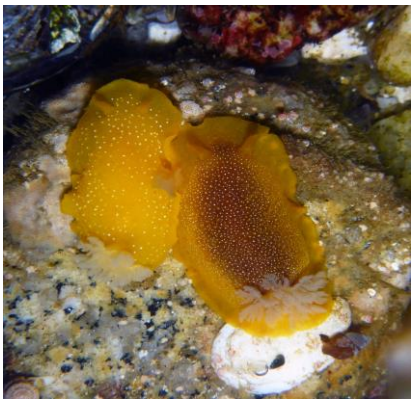

C)

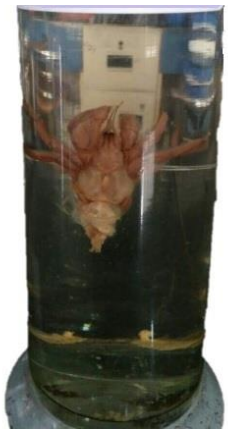

D)

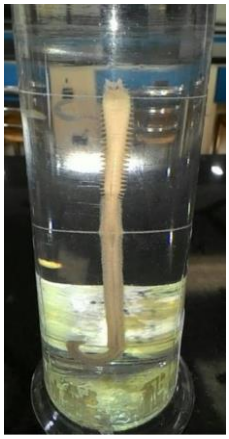

Q 4.

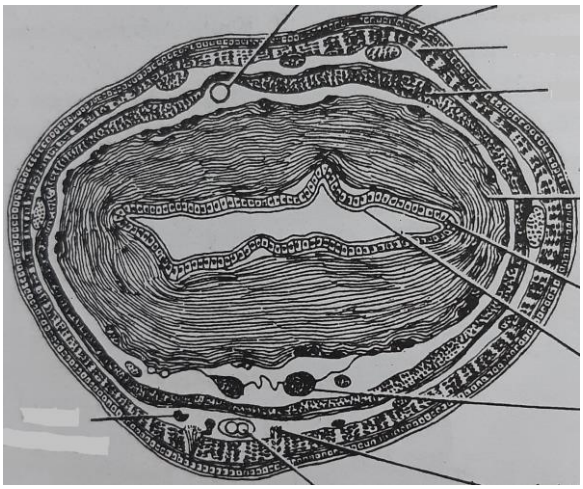

Give a detailed account of the following diagram: **3**

<u>NOTE:</u> Submit your answer script either through e-mail (zoo2020logy@gmail.com) or WhatsApp (7908731207).